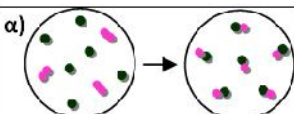


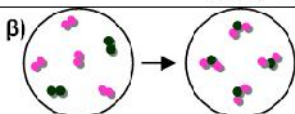


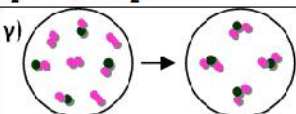


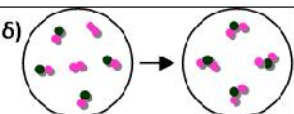
$2 \text{ NO} + \text{O}_2 \rightarrow 2 \text{ NO}_2$

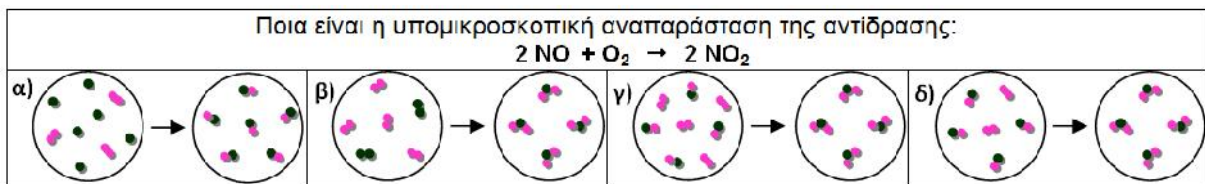
Ποια είναι η υπομικροσκοπική αναπαράσταση της αντίδρασης:

α) 


β) 


γ) 


δ) 



Ποια από τις παρακάτω αντιδράσεις αντιστοιχεί στο παραπάνω σχήμα;

α) 

β) 

γ) 

δ) 